Pumpkin Bonds for 10

How many pumpkins?	Draw how many more you need to make 10
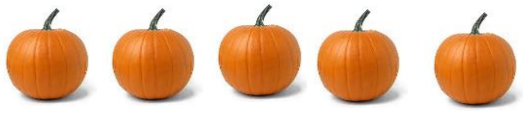	5 + _____ = 10
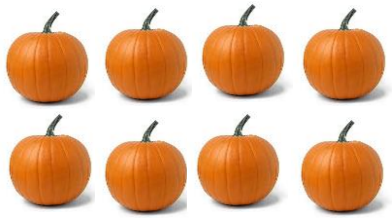	8 + _____ = 10
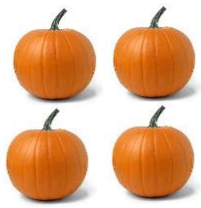	4 + _____ = 10
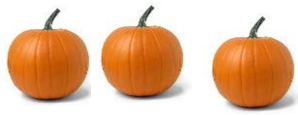	3 + _____ = 10
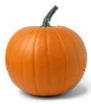	1 + _____ = 10